Brain Teasers Interview Puzzles Questions with Answers Pdf

Questions : 1

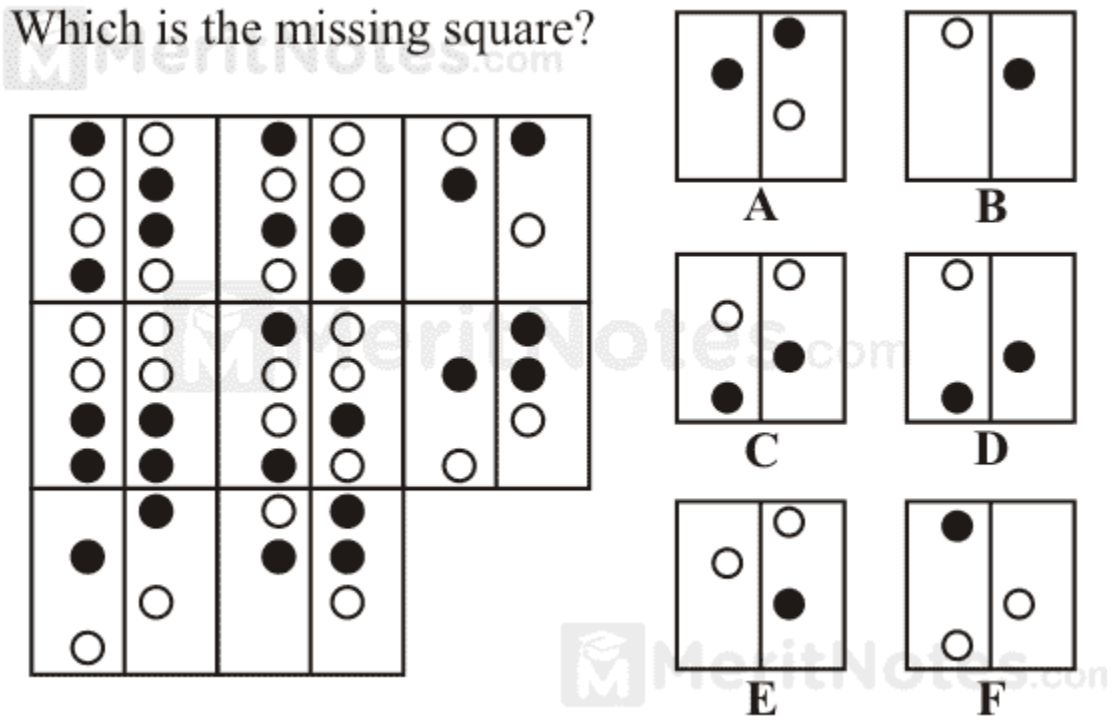

Ans: E

Looking across and down, two white circles in the same position in the first two squares equals a black circle in the same position in the third square, and vice versa; but black and white in the same position equals a blank in the third square.

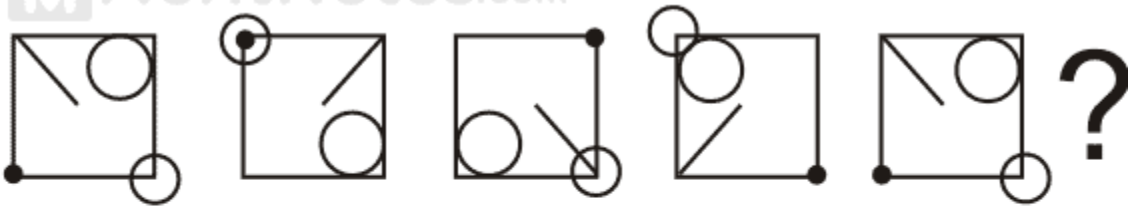

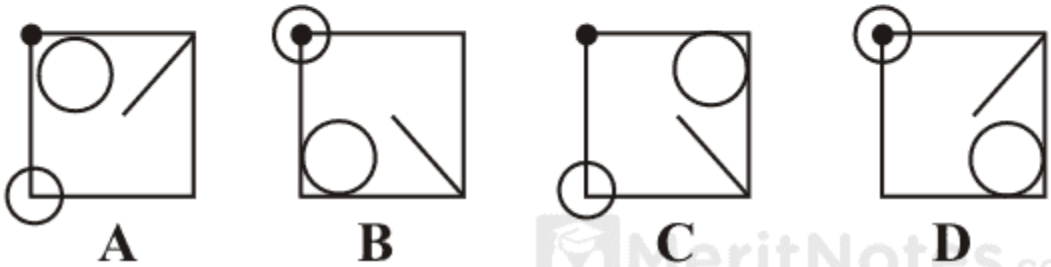

Questions : 2

What comes next?

Ans: D

The diamond next to the end always moves to the front and the diamond third from the front always moves to the end.

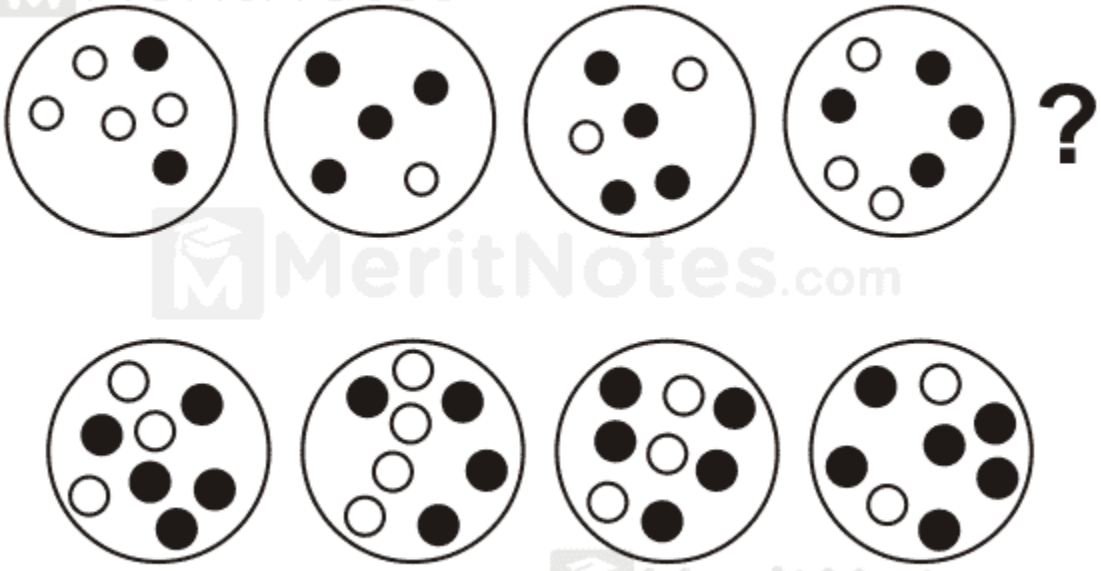

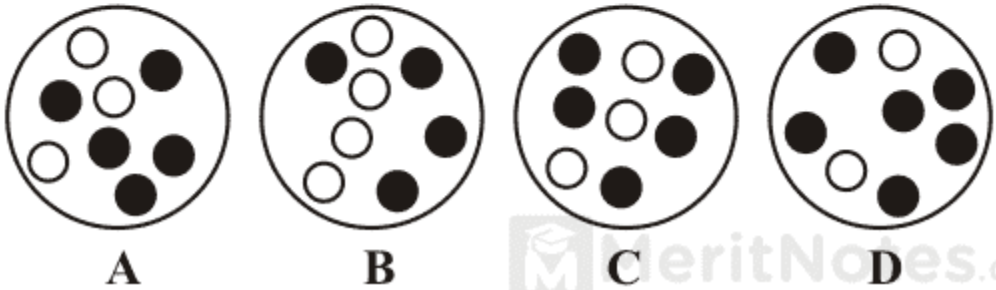

Questions : 3

What comes next?

Ans: B

Black dots are worth two points and white dots one point. The score progresses 8 - 9 - 10 - 11. B is thus valued at 12. A and C are 13 and D is 14.

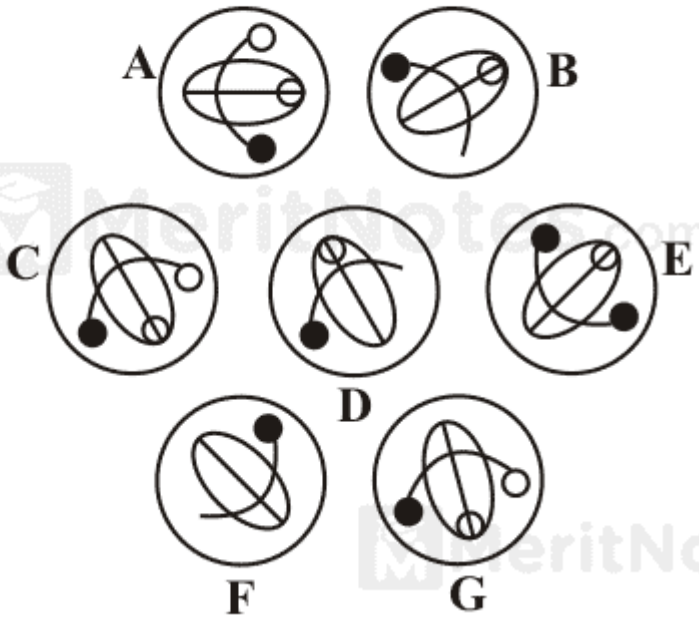

Questions : 4

Which is the odd one out?

Ans: F

A and G are the same, as are C and E, and B and D.

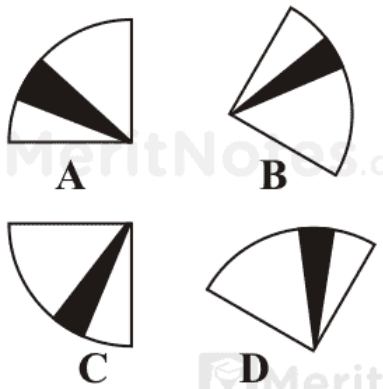

Questions : 5

Which is the odd one out?

Ans: D

The rest are the same figure.

meritnotes.com