Difficult Sequence Puzzles Questions and Answers pdf

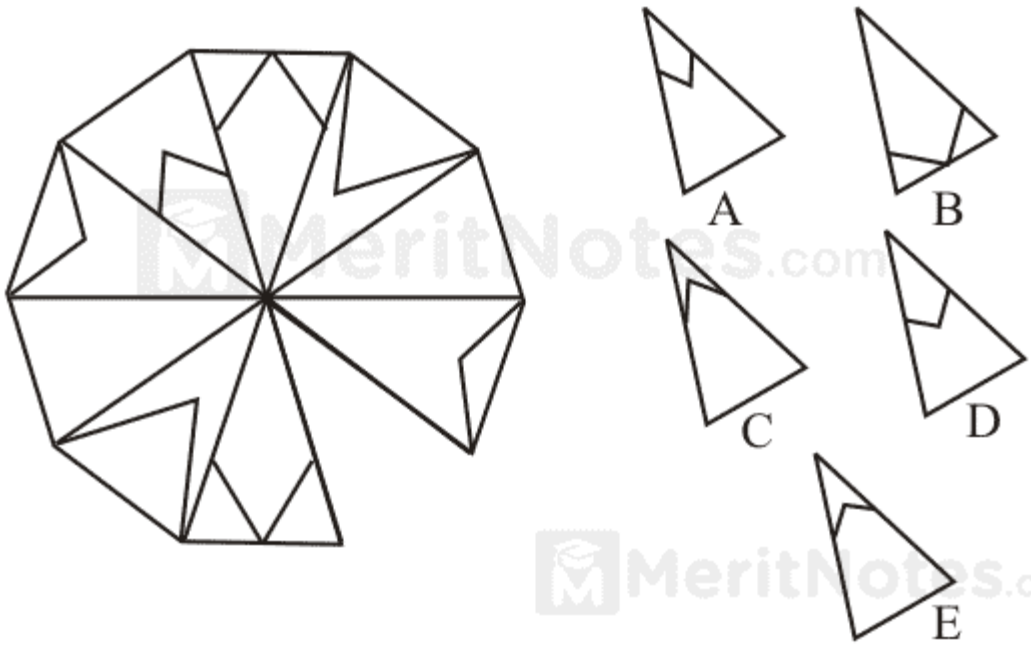

Questions : 1

Find the missing section from the options below.

Ans: D

Opposite segments are a mirror image of each other.

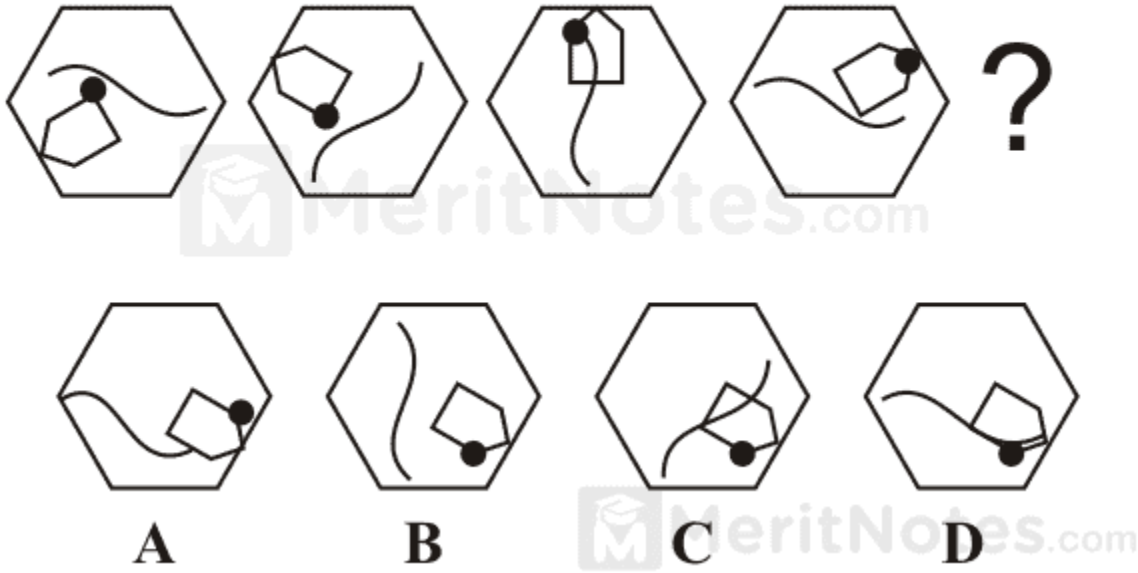

Questions : 2

Which hexagon replaces the question mark?

Ans: C

Swirl moves 120° clockwise; black dot moves corner to corner of the pentagon clockwise; pentagon moves 60° clockwise.

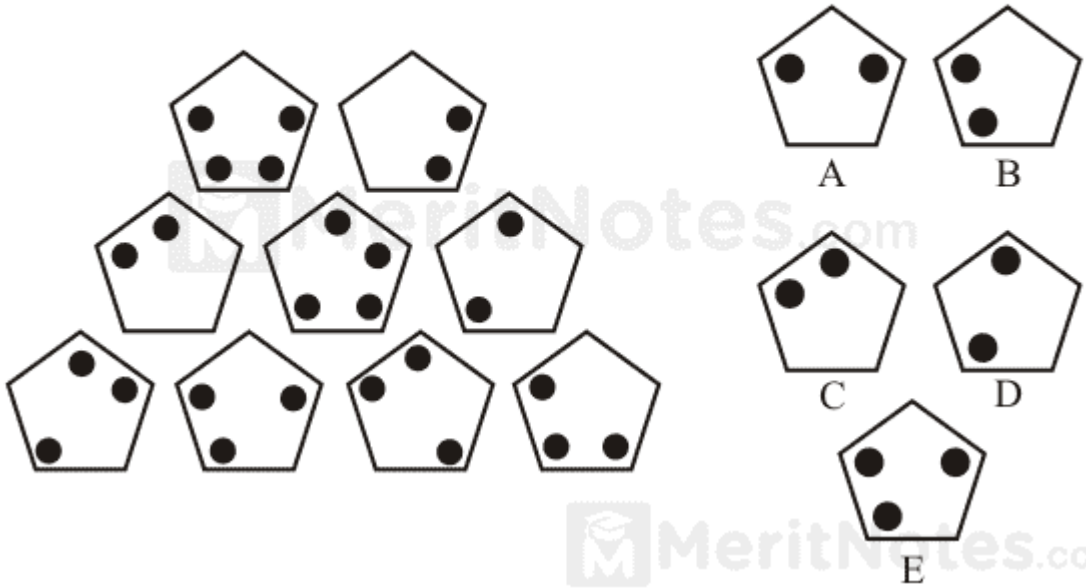

Questions : 3

Which pentagon should replace the question mark?

Ans: B

Each pentagon is made by superimposing the two pentagons below it and removing overlapping parts.

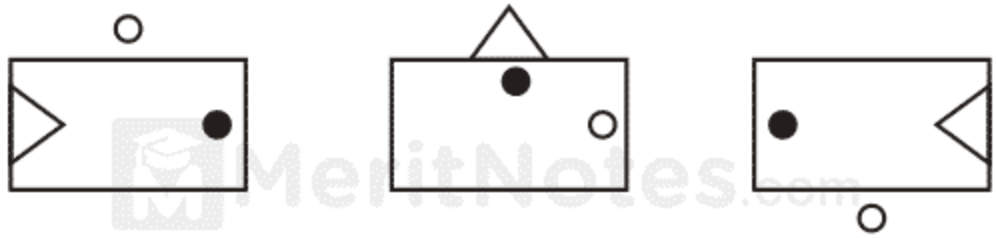

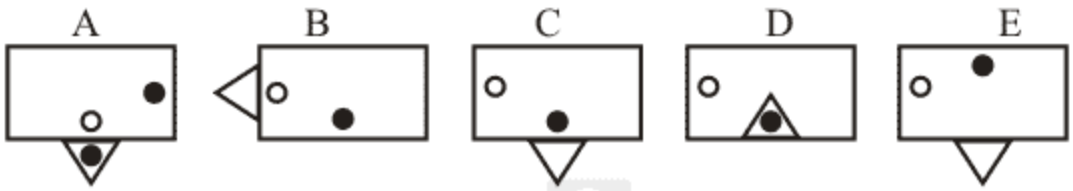

Questions : 4

What continues the above sequence?

Ans: C

The triangle moves clockwise one side at each stage and alternates between the inside and the outside of the rectangle. The white dot behaves in the same way as the triangle. The black dot moves counterclockwise one side inside the rectangle.

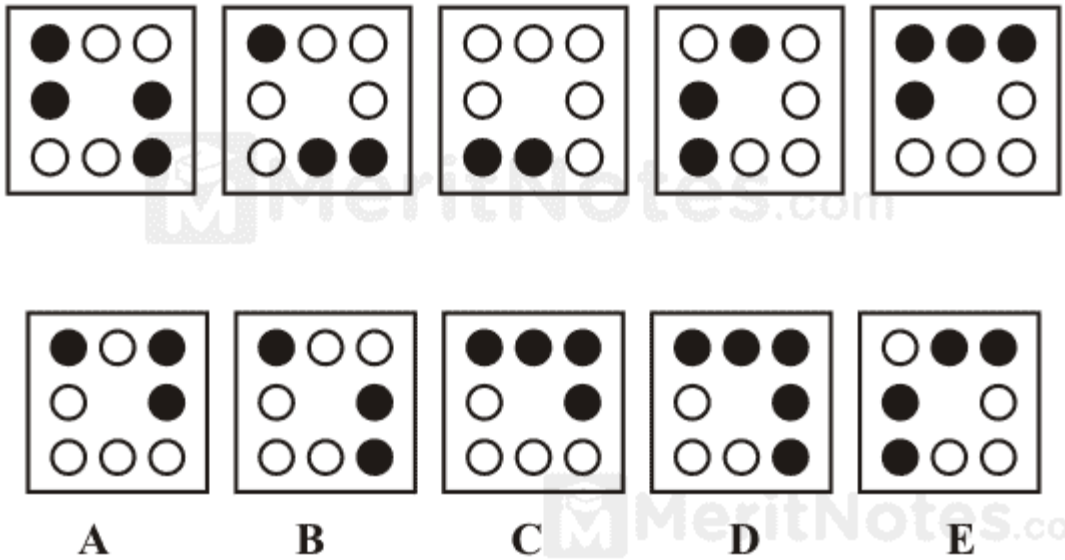

Questions : 5

What comes next?

Ans: A

The circles move round one place clockwise at each stage; however, the dot previously at the top left hand corner always changes black to white or vice versa at the next stage.

meritnotes.com