IBPS Puzzles Questions and Answers Pdf

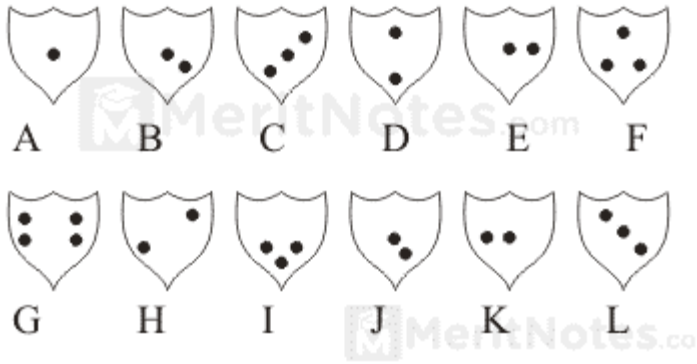

Questions : 1

Which two of these shields are identical?

Ans: B and J

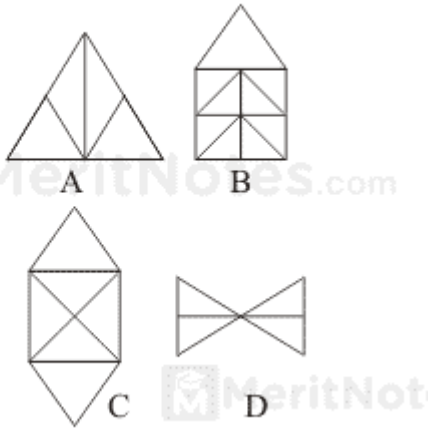

Questions : 2

Which of these contains the most triangles?

Ans: B

A contains 7 triangles

B contains 11 triangles

C contains 10 triangles

D contains 6 triangles

Questions : 3

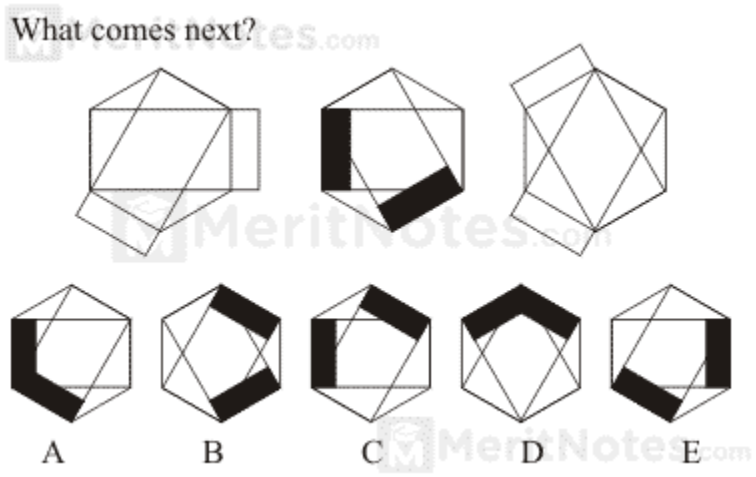

Ans: C

The whole figure is rotating one side clockwise at each stage. The flaps alternate outside then inside the figure. When inside they are black.

Questions : 4

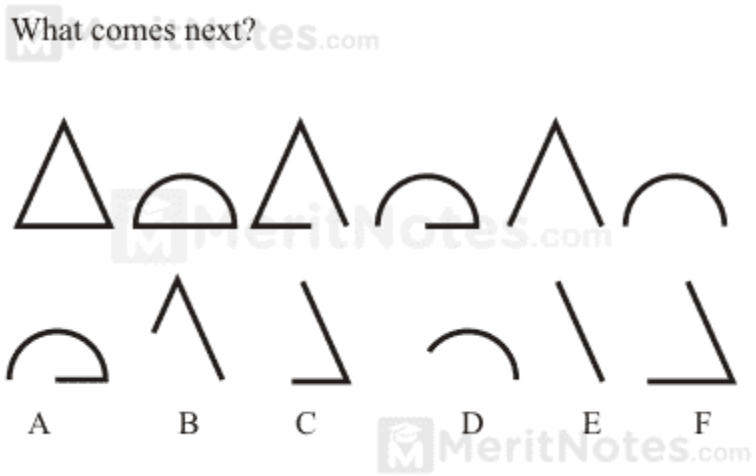

Ans: B

There are two alternate sequences with a piece of each figure disappearing at each stage.