Logical Thinking Puzzles Questions with Answers Pdf

Questions : 1

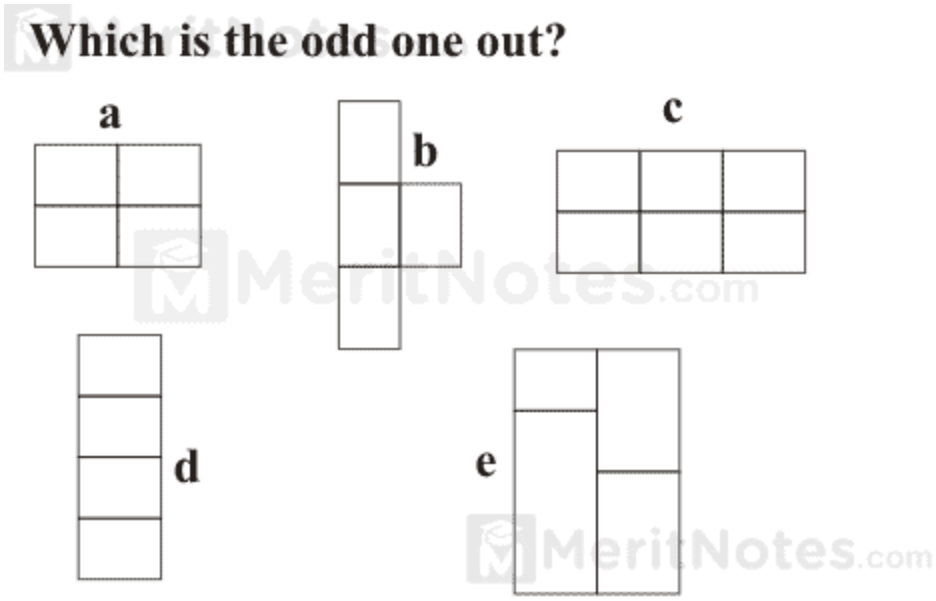

View Answer

Ans: A

It is made up of six lines whereas the remainder are made up of seven lines.

Questions : 2

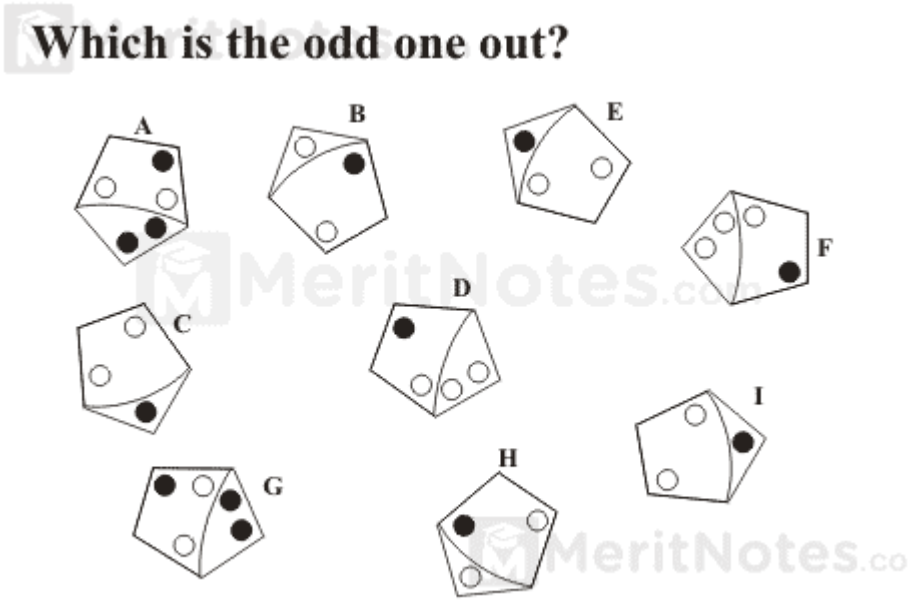

View Answer

Ans: C

A and G are the same; as are D and F, B and H, and I and E.

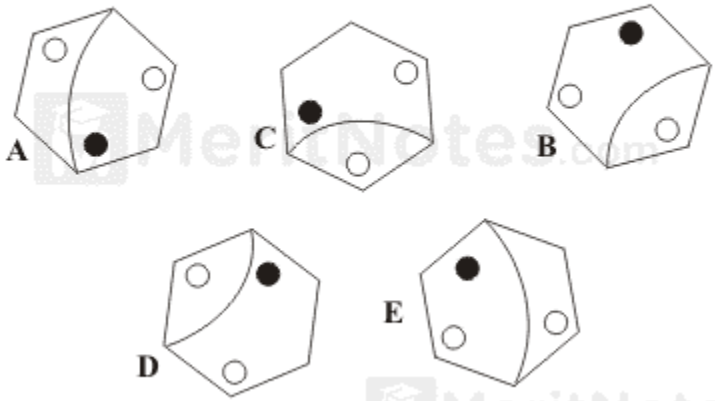

Questions : 3

Which of A, B, C, D or E is the odd one out?

MeritNotes.com

View Answer

Ans: B

A is the same as E rotated, and C is the same as D.

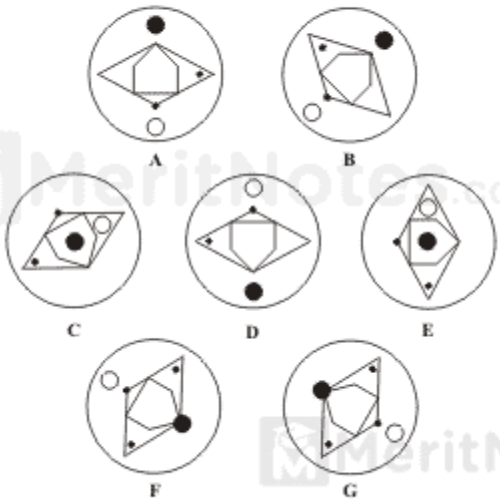

Questions : 4

Which of these is the odd one out?

View Answer

Ans: B

A same as D

F same as G

E same as C

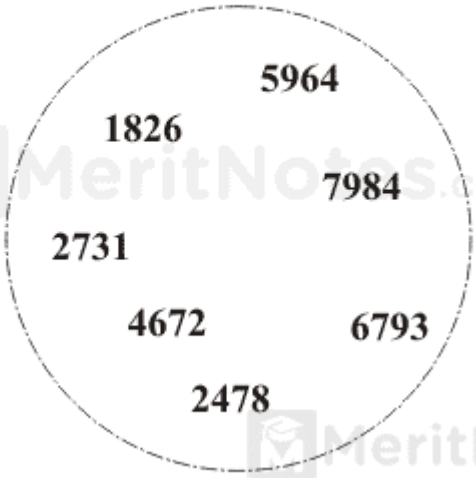

Questions : 5

Which number is the odd one out?

View Answer

Ans: 7984

In all the others multiply the middle two digits to obtain the first and fourth digits, for example 5964, where 9 x 6 = 54.

meritnotes.com